Reversible and Irreversible Changes

reversible

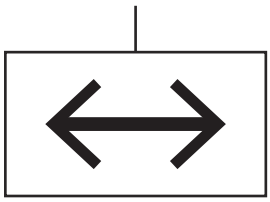

irreversible

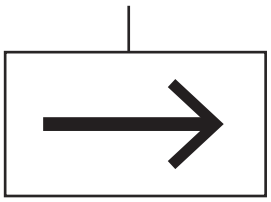

Using the key above draw the correct arrow between the pictures. Write whether each transformation is a reversible or an irreversible change.

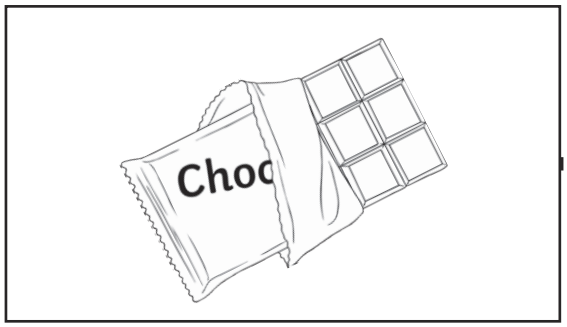

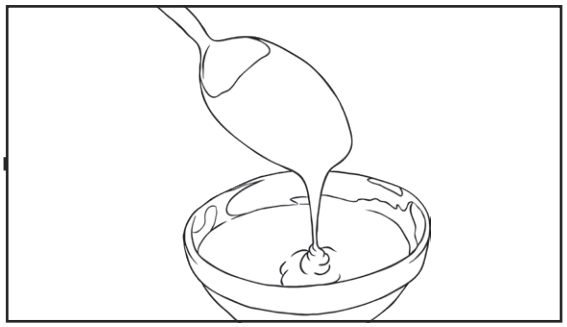

Melting chocolate is _____ change.

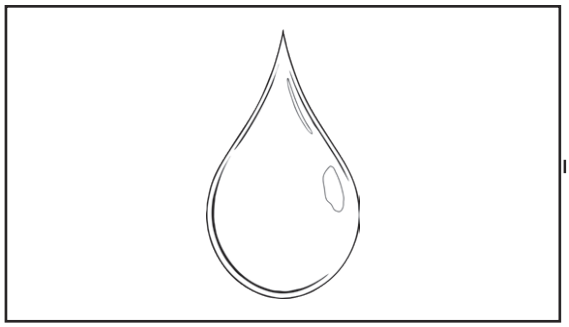

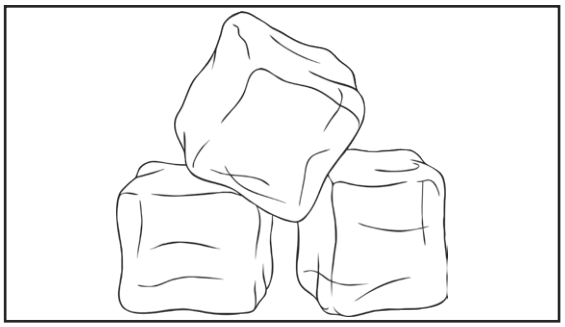

Freezing water is _____ change.

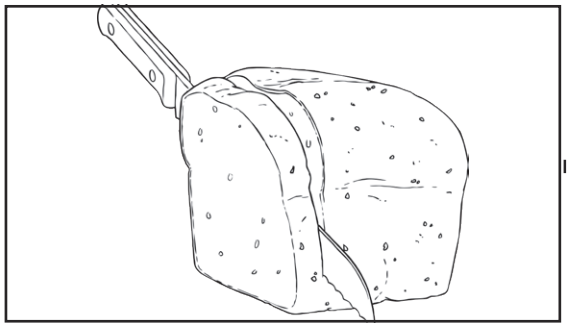

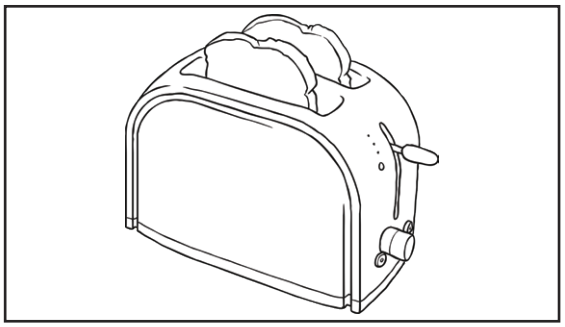

Toasting bread is _____ change.

Answers

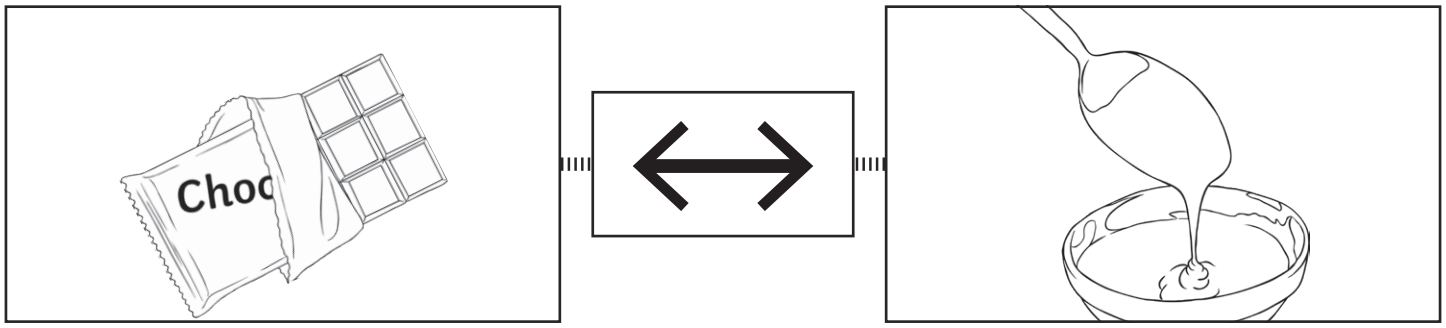

Melting chocolate is **a reversible** change.

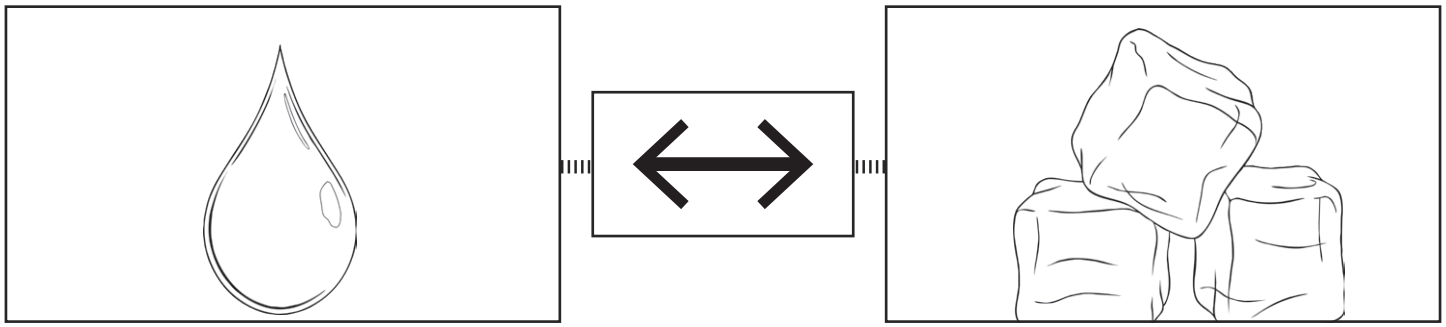

Freezing water is **a reversible** change.

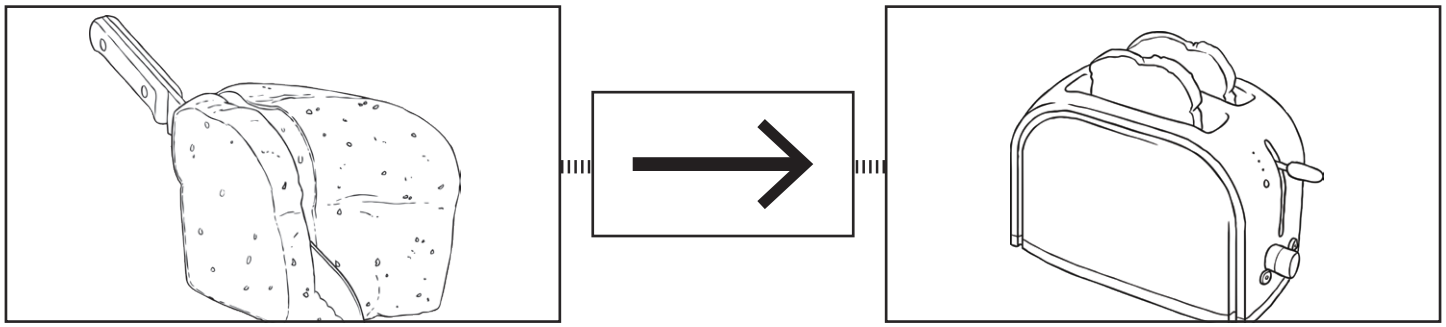

Toasting bread is **an irreversible** change.